Telling the time

Resource sheet 1

1.

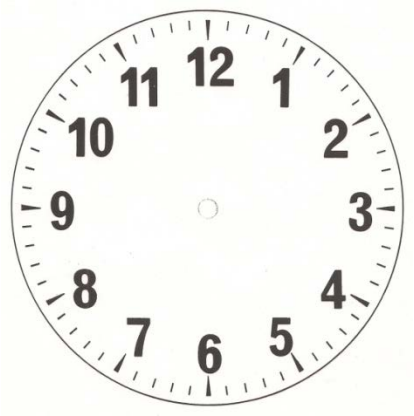

55 minutes past 6 o’clock

:

2.

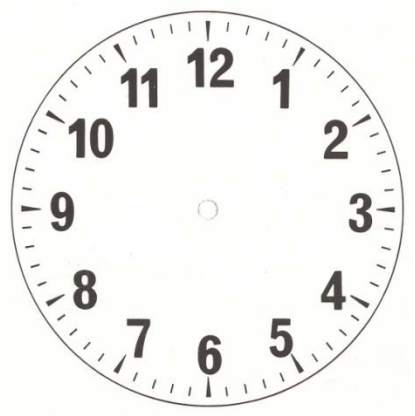

35 minutes past 7 o’clock

:

3.

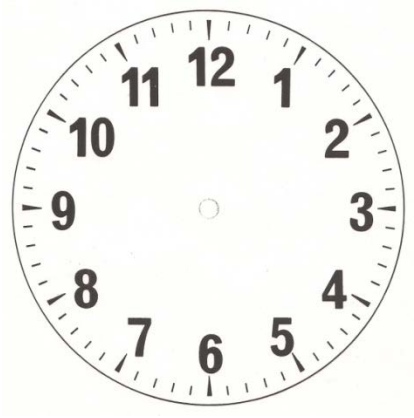

10 minutes past 1 o’clock

:

4.

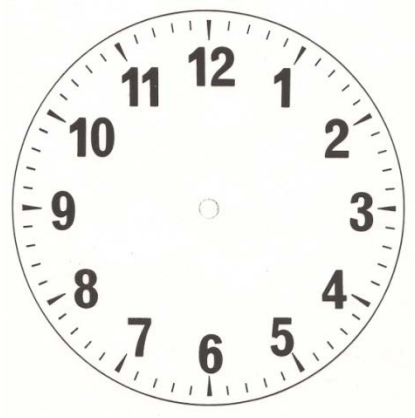

45 minutes past 11 o’clock

:

5.

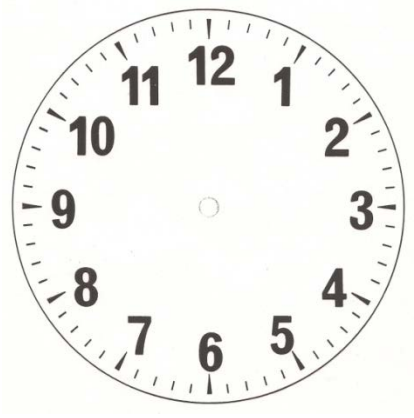

20 minutes past 4 o’clock

:

6.

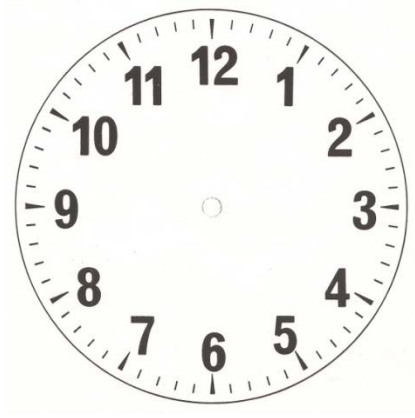

40 minutes past 9 o’clock

:

Original material © Cambridge-Hitachi 2015

Telling the time

Resource sheet 2

1.

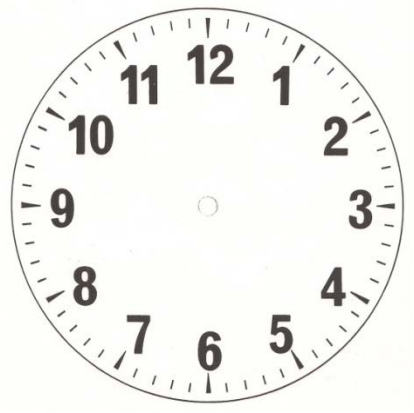

41 minutes past 2 o'clock

a [:]

b How many minutes to 3 o'clock? [ ]

2.

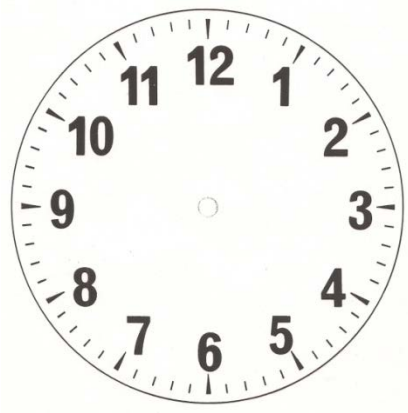

57 minutes past 4 o'clock

a [:]

b How many minutes to 5 o'clock? [ ]

3.

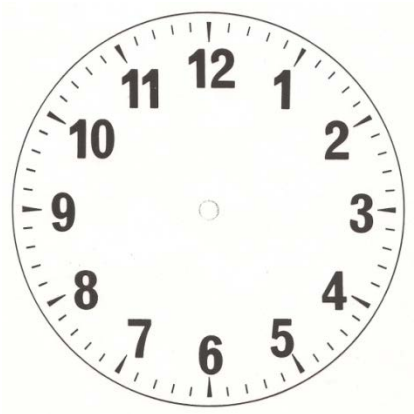

12 minutes past 10 o'clock

a [:]

b How many minutes to 11 o'clock? [ ]

4.

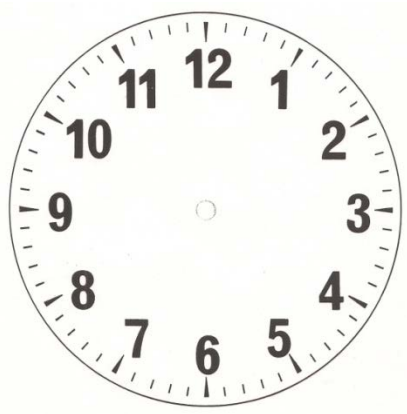

31 minutes past 8 o'clock

a [:]

b How many minutes to 9 o'clock? [ ]

5.

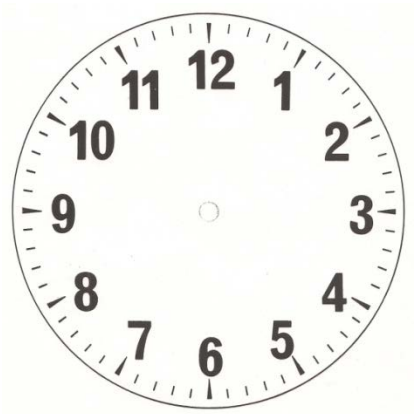

27 minutes past 7 o'clock

a [:]

b How many minutes to 8 o'clock? [ ]

6.

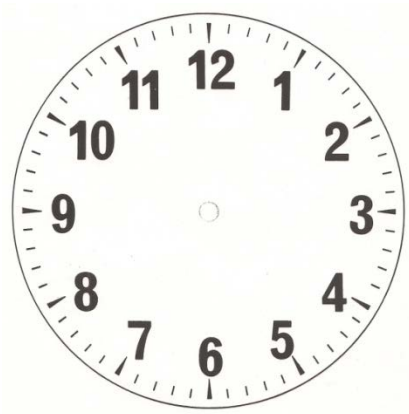

6 minutes past 9 o'clock

a [:]

b How many minutes to10 o'clock? [ ]

Original material © Cambridge-Hitachi 2015

Telling the time

Resource sheet 3

1.

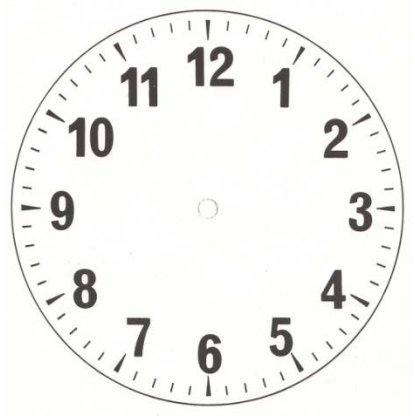

15 minutes past 1 o’clock

:

2.

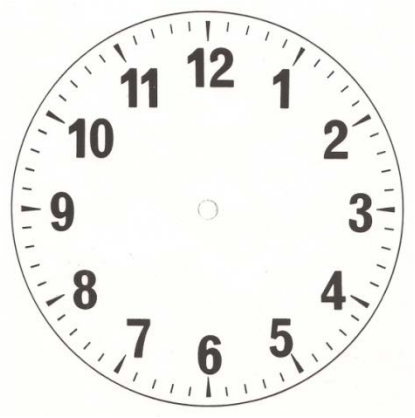

30 minutes past 7 o’clock

:

3.

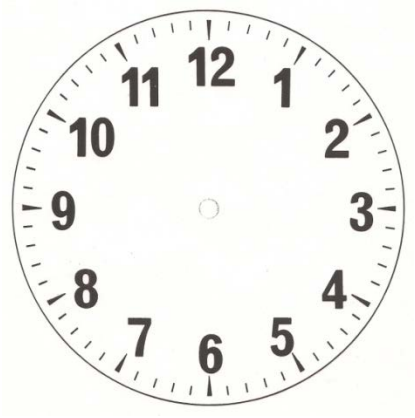

45 minutes past 3 o’clock

:

4.

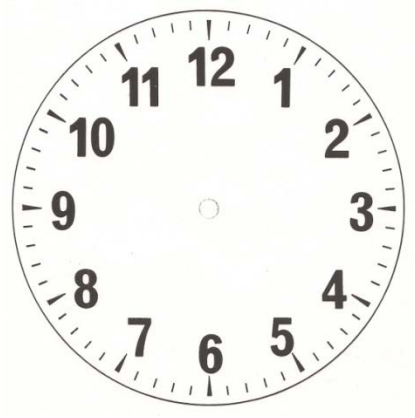

8 o’clock

:

5.

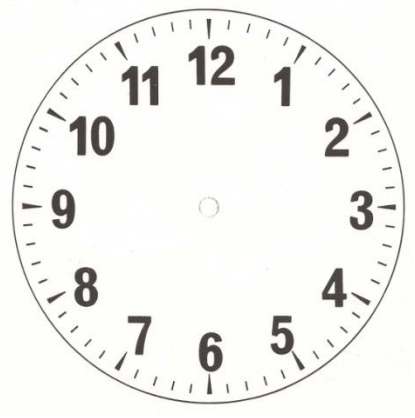

15 minutes past 5 o’clock

:

6.

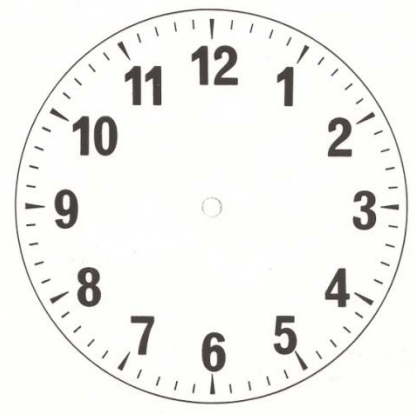

30 minutes past 9 o’clock

:

Original material © Cambridge-Hitachi 2015